NAME _____ DATE _____

CAMPARING THE NUMBERS

Count the objects and fill in the number bond and place value chart. Complete the sentences to add the tens and ones.

1) 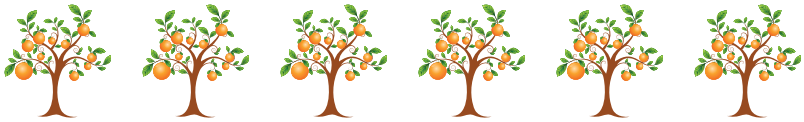

6 x 10 = 60

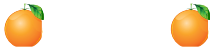

2 x 1 = 2

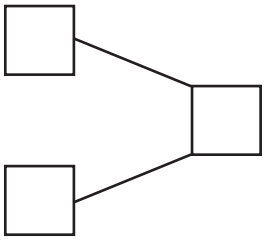

60 + 2 = ____.

How much 62 is more than 60 ? Ans: ____.

---

2) 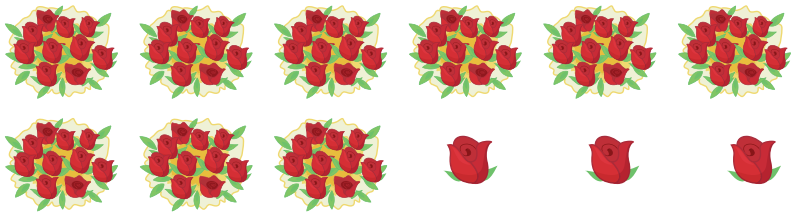

9 x 10 = 90

3 x 1 = 3

Tens	Ones

90 + 3 = ____.

How much 93 is more than 90 ? Ans: ____.

---

3) 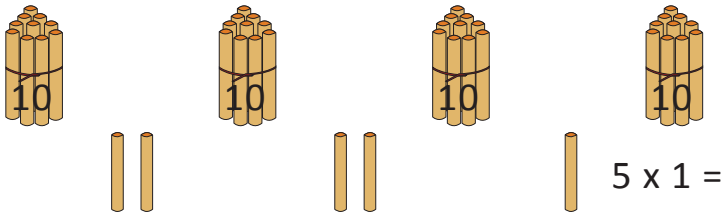

4 x 10 = 40

5 x 1 = 5

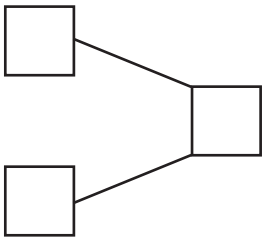

40 + 5 = ____.

How much 45 is more than 40 ? Ans: ____.

---

4) 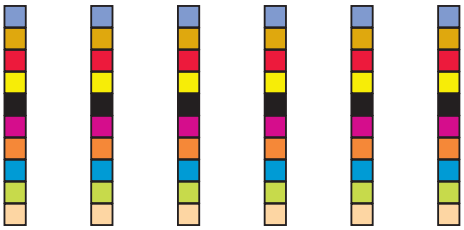

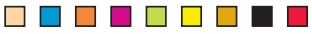

6 x 10 = 60

9 x 1 = 9

Tens	Ones

60 + 9 = ____.

How much 69 is more than 60 ? Ans: ____.

edubuzzkids.com © 2013. All Rights Reserved.